DIRECTION & DISTANCE SENSE TEST BASED VERBAL REASONING PRACTICE QUESTIONS AND ANSWERS PDF WITH EXPLANATION

For All Competitive SSC, Bank, IBPS, UPSC, Railway, IT & Other Govt. Exams

Created By Careericons Team

Q1. From her home Prerna wishes to go to school. From home she goes toward North and then turns left and then turns right, and finally she turns left and reaches school. In which direction her school is situated with respect to her home ?

a) South – East

b) North– West

c) North – East

d) South – West

Q2. Roopa starts from a point and walks 15 metre towards west, turns left and walks 12 metre, turns right again and walks. What is the direction she is now facing?

a) East

b) West

c) South

d) North

Q3. A dog run 20m towards East and Turns to right runs 10m and turns to right runs 10m and again turns to left run 5m and then turns to left runs 12m and finally turns to left and runs 5m .Now which direction cat facing?

a) north

b) south

c) west

d) east

e) None of these

---

careericons.com

Q4. Kate walks 4 km towards South. She then turns towards her left and walks 8 km more. After that she turns left again and walks another 8 km. Here, she meets her friend coming from the opposite direction and they both stop here. Which direction would she be facing ?

a) East

b) North

c) South

d) West

5000+ FREE VERBAL REASONING QUESTION BANK FOR ALL SSC, UPSC, BANK, RAILWAY EXAMS

Free Practice MCQs » Download More PDF » Free Online Quiz »

Q5. Eight people A, B, C, D, E, F, G and H are seated as shown in the figure. All are facing outwards. If A and B interchange their places with each and D and H interchange their places with each other then which one of the following statements is not correct ?

a) G is facing West

b) H is facing South–East

c) B is facing North

d) A is facing North–West

Q6. Ashok went 8 kms South and turned West and walked 3 kms, again he turned North and walked 5 kms. He took a final turn to East and walked 3 kms. In which direction was Ashok from the starting point ?

a) West

b) North

c) East

d) South

---

careericons.com

Q7. Ramesh walks 2 km to west and turns to his right and walks 3 km and turns right and walks 2 km and finally turns to his right. Which direction is he facing ?

a) North

b) West

c) East

d) South

Q8. Ram walks 10 m South his house, turns left and walks 25 m, again turns left and walks 40 m, then turn right and walks 5 m to reach his school. In which direction is the school from his house ?

a) North-east

b) North

c) East

d) South-west

e) None of these

Q9. A rat run 20' towards East and turns to right runs 10', and turns to right runs 9', and again turns to left runs 5' and then turns to left runs 12' and finally turns to left and runs 6'. Now what direction is the rat facing ?

a) WEST

b) NORTH

c) EAST

d) SOUTH

Q10. A and B start from a point simultaneously. A moves to his East and travels 2 km, and B moves to his south and travels 2 km. A takes turn 90° clockwise and travels 2 km. B takes left turn 90° anticlockwise and travels 2 km. Where would they be found from the starting point?

a) A in East and B in North region

b) Both in East region

careericons.com

c) Both in South – East region

d) A in south and B in North region

Q11. Ravi is walking in the East direction. After covering a distance of one kilometre, he turns 45° left and then 90° right. In which direction is he now?

a) North–West

b) West

c) North–East

d) North

Q12. If A is to the south of B and C is to the east of B, in which direction is A with respect to C?

a) South-west

b) North-west

c) North-east

d) South-east

1000+ FREE DIRECTION & DISTANCE SENSE TEST BASED QUESTIONS AND ANSWERS FOR ALL COMPETITIVE EXAMS

Free Practice MCQs » Download More PDF » Free Online Quiz »

Q13. At dusk, Rohit started walking facing the sun. After a while, he met his friend and both turned to their left. They halted for a while and started moving by turning again to their right. Finally Rohit waved ‘good bye’ to his friend and took a left turn at a corner. At which direction is Rohit moving now ?

a) North

b) South

c) West

d) East

---

careericons.com

Q14. Eight people A, B, C, D, E, F, G and H are placed as shown in the diagram. All are facing in the outward direction. If all of them move anticlockwise to three places then. A E F G H B C D N

a) H is facing North–West

b) B is facing West

c) E is facing East

d) A is facing South

Q15. Kamu walks 5 kms straight from her house towards west then turns right and walks 3 kms. There-after she takes left turn and walks 2 km. Further, she turns left and walks 3 km. Finally, she turns right and walks 3 kms. In what direction she is now from her house?

a) South

b) North

c) West

d) East

Read More direction distance test Question and Answes »

Answers to the above questions :

Q1. Answer: (b)

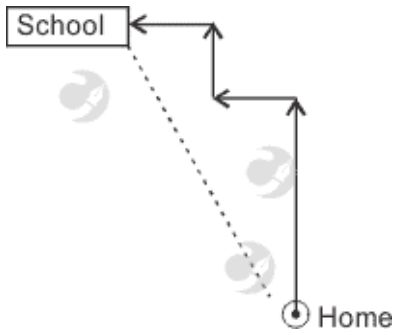

It is clear from the diagram that school is in North-West direction with respect to home.

careericons.com

Q2. Answer: (b)

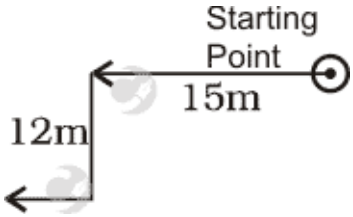

Q3. Answer: (a)

5000+ VERBAL REASONING TOPIC WISE MCQ QUESTION BANK WITH SOLVED ANSWERS & FREE PDF

ANALOGY BLOOD RELATIONS CODING & DECODING CLASSIFICATION

VENN DIAGRAMS CLOCKS CALENDAR PUZZLES TEST

DIRECTION & DISTANCE SENSE TEST ASSERTION & REASON

CAUSE AND EFFECT SEATING ARRANGEMENTS STATEMENT & CONCLUSION

SERIES COMPLETION STATEMENT & ARGUMENTS

STATEMENT & ASSUMPTIONS STATEMENT & COURSE OF ACTION

PASSAGE & CONCLUSION SEQUENTIAL TEST MATHEMATICAL OPERATIONS

WORD FORMATION ALLIGATION & MIXTURES

Q4. Answer: (b)

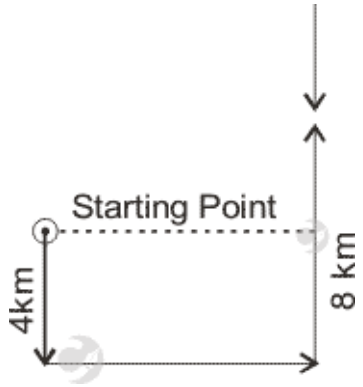

Kate is facing towards North.

Q5. Answer: (d)

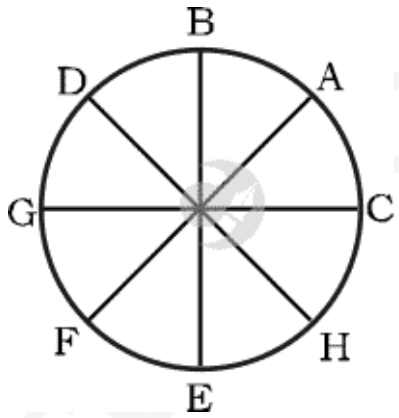

New arrangement

All are facing outwards.

A is facing North-East.

Q6. Answer: (d)

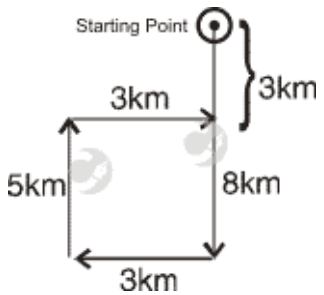

It is clear from the diagram that Ashok was in South direction from the starting point.

Q7. Answer: (d)

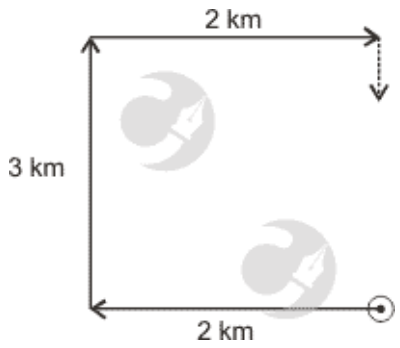

Now, Ramesh is facing South.

Q8. Answer: (a)

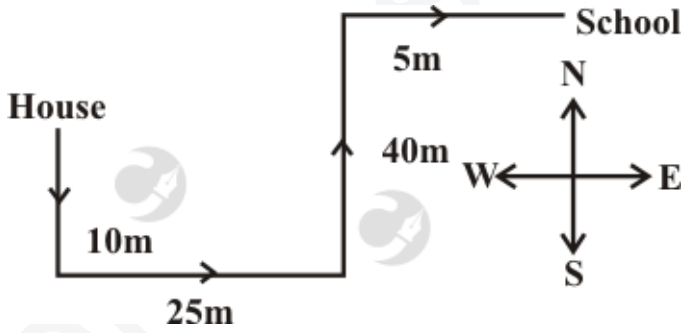

School is in north – east direction.

Q9. Answer: (b)

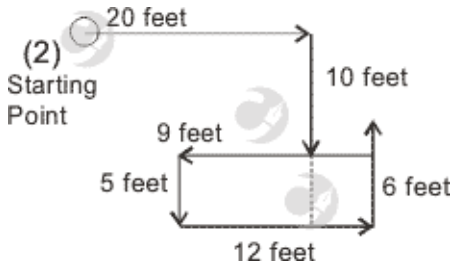

The rat is facing towards north.

Q10. Answer: (c)

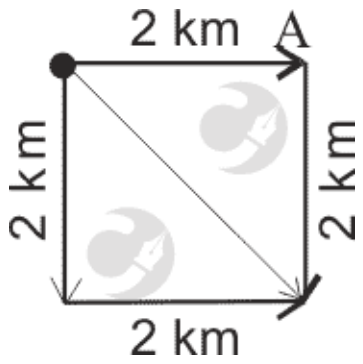

Both are South-East region from the starting point.

Q11. Answer: (c)

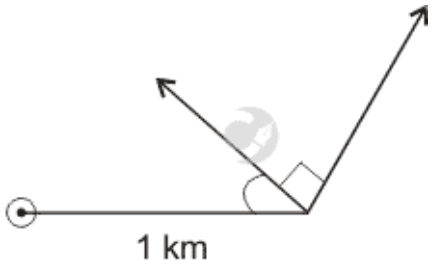

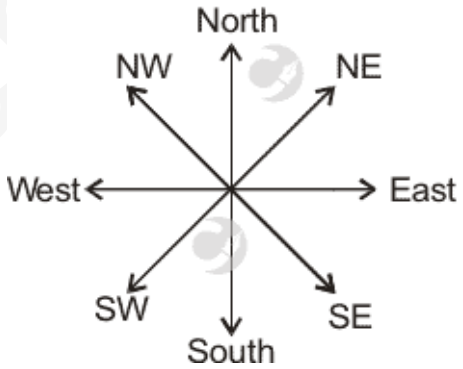

Q12. Answer: (a)

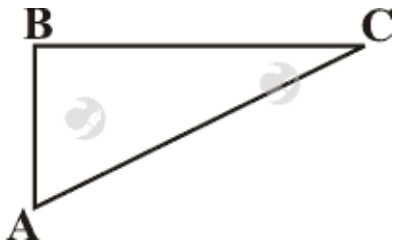

Q13. Answer: (b)

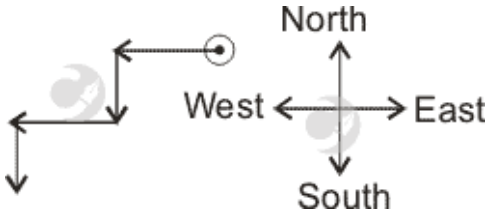

At dusk, Sun will be in the West.

Rohit is moving towards South.

Q14. Answer: (c)

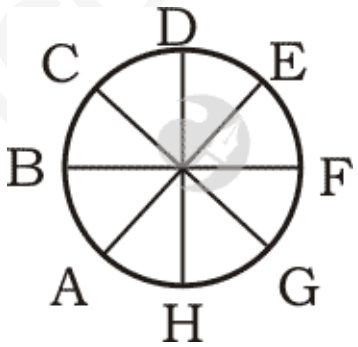

The new arrangement of A, B, C, D, E, F, G and H:

E is facing North-East.

H is facing South

A is Facing South-West.

Q15.

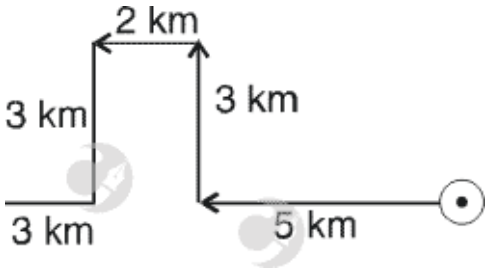

Answer: (c)

It is clear from the diagram that Kamu is to the west of her house.

On our site **Careerions.com**, You can find all the content you need to prepare for any kind of exam like. **Verbal Reasoning, Non-Verbal Reasoning, Aptitude, English, Computer, History, Polity, Economy, Geography, General Science, General Awareness** & So on. Make use of our expert-curated content to get an edge over your competition and prepare for your exams effectively.

Practice with our **Free Practice MCQs, Mock Tests Series, Online Quiz** and get an idea of the real exam environment. Keep track of your progress with our detailed performance reports. They are perfect for competitive exam preparation, as well as for brushing up on basic & fundamental knowledge. The questions are updated regularly to keep up with the changing syllabuses.

careericons.com