DIRECTION & DISTANCE SENSE TEST BASED VERBAL REASONING PRACTICE QUESTIONS AND ANSWERS PDF WITH EXPLANATION

For All Competitive SSC, Bank, IBPS, UPSC, Railway, IT & Other Govt. Exams

Created By Careericons Team

Q1. Point 'K' is situated in north-west direction from 'P' at the distance of 2 km. Point 'R' is situated in south-West direction from 'K' at the distance of 2 km. Point 'M' is situated in North-West direction form 'R' at the distance of 2km. At last 'T' is situated in South-West direction from 'M' at the distance of 2 km. In which direction is 'T' from point 'P'?

a) North

b) West

c) East

d) South

Q2. Raju is the neighbour of Ramu and he lives in South-East at the distance of 100 m. Verma is the neighbour of Raju and he lives in south- west direction and 100 m distance from Raju. Mr. Singht is the neighbour of Ramu and lives 100 m is North-East direction from Ramu. In which direction is Mr. Singh living from Mr. Verma?

a) South-West

b) North-East

c) North-West

d) South

Q3. A rat runs 20' towards East and turns to right, runs 10' and turns to right, runs 9' and again turns to left, runs 5' and then turns to left, runs 12' and finally turns to left and runs 6'. Now, which direction is the rat facing ?

a) West

b) South

careericons.com

c) North

d) East

Q4. I am Standing at the centre of a circular field. I go down south to the edge of the field and then turning left I walk along the boundary of the field equal to three-eights of its length. Then I turn left by 45° and go right across to the opposite point to the boundary. In which direction am I from the starting point?

a) West

b) North

c) North-west

d) South-west

5000+ FREE VERBAL REASONING QUESTION BANK FOR ALL SSC, UPSC, BANK, RAILWAY EXAMS

Free Practice MCQs » Download More PDF » Free Online Quiz »

Q5. Eight people A, B, C, D, E, F, G and H are placed in this manner. B N A H C E F W G All are facing outwards. If all of them move two positions in clockwise direction, then the directions, H will be facing, is

a) North-west

b) North-east

c) North

d) East

Q6. I am facing South. I turn right and walk 20 m. Then I turn right again and walk 10 m. Then I turn left and walk 10 m and then turning right walk 20 m. Then I turn right again and walk 60 m. In which direction am I from the starting point ?

a) North-west

b) North-east

c) East

careericons.com

d) North

Q7. I went 15 m to the north, then I turned west and covered 10 m, then I turned south and covered 5 m and then turned east and covered 10 m. In which direction am I from the starting point ?

a) North

b) West

c) East

d) South

Q8. A man starts from a point, walks 4 miles North, turns to his right and walks 2 miles, again turns to his right and walks 2 miles, again turns to his right and walks 2 miles. In which direction would he be now ?

a) East

b) South

c) North

d) West

Q9. Deepa starts walking northwards and after a while, she turns to her right. After walking some distance, she turns to her left and walks a distance of one kilometre. She then turns to her left again. In which direction is she moving now ?

a) East

b) West

c) North

d) South

Q10. If Ram's house is located to the south of Krishna's house and Govinda's house is to the east of Krishna's house, in what direction is Ram’s house situated with respect to Govinda's house ?

a) South-East

careerions.com

b) North-West

c) North-East

d) South-West

Q11. John, in the morning, started walking towards North and then turn towards opposite side of the sun. He then turns left again and stops. Which direction is he facing now?

a) South

b) West

c) North

d) East

Q12. A taxi driver commenced his journey from a point and drove 10km towards North and turned to his left and drove another 5 km. After waiting to meet one of his friends, he turned to his right and continuted to drive another 10 km. He has covered a distance of 25 km so far but in which direction he now may be?

a) West

b) East

c) North

d) South

1000+ FREE DIRECTION & DISTANCE SENSE TEST BASED QUESTIONS AND ANSWERS FOR ALL COMPETITIVE EXAMS

Free Practice MCQs » | Download More PDF » | Free Online Quiz »

Q13. One morning after sunrise, Gopal was standing facing a pole. The shadow of the pole fell exactly to his right. Which direction was he facing ?

a) East

b) Data inadequate

c) West

d) South

e) None of these

Q14. A taxi driver commenced his journey from a point and drove 10 km toward north and turned to his left and drove another 5 km. After waiting to meet a friend here, he turned to his right and continued to drive another 10 km. He has covered a distance of 25 km so far , but in which direction would he be now ?

a) East

b) North

c) South

d) South-east

Q15. Going 50 m to the South of her house, Radhika turns left and goes another 20 m. Then, turning to the North, she goes 30 m and then starts walking to her house. In which direction is she walking now ?

a) North

b) East

c) South-east

d) North-west

Read More direction distance test Question and Answes »

Answers to the above questions :

Q1.

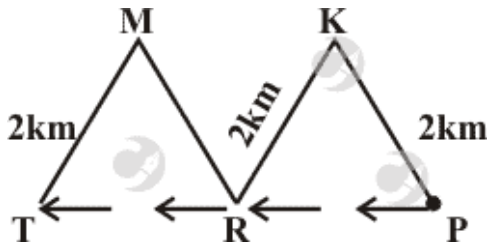

Answer: (b)

West

careericons.com

Q2. Answer: (b)

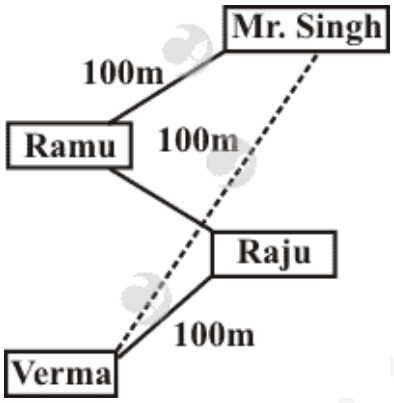

Mr. Singh is in North-East direction from Verma.

Q3. Answer: (a)

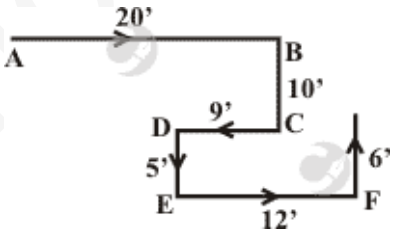

The movements of the rat from A to G are as shown in Figure.

Clearly, it is finally walking in the direction of FG i.e. North.

5000+ VERBAL REASONING TOPIC WISE MCQ QUESTION BANK WITH SOLVED ANSWERS & FREE PDF

ANALOGY BLOOD RELATIONS CODING & DECODING CLASSIFICATION

VENN DIAGRAMS CLOCKS CALENDAR PUZZLES TEST

Q4. Answer: (d)

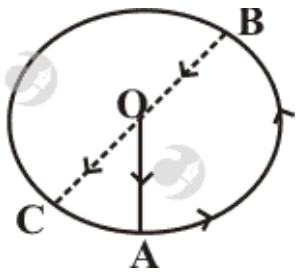

The movements are as indicated in the figure (O to A, A to B, and B to C).

Clearly, C lies to the South-west of O. B

Q5. Answer: (c)

H will move to the position of B and B is facing North-East.

Q6. Answer: (c)

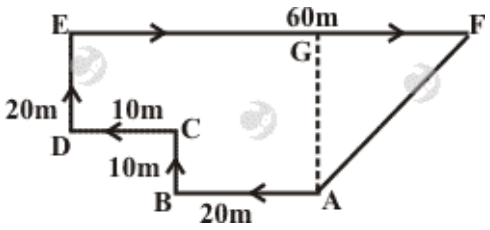

The movements of the person are from A to F, as shown in Figure.

Clearly, the final position in F which is to the North-east of the starting point A

careericons.com

Q7. Answer: (a)

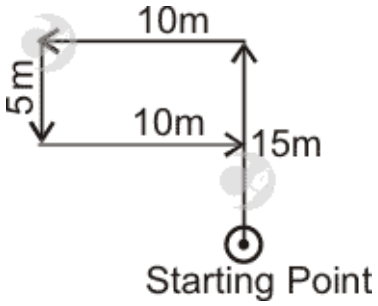

Now, I am towards north from the starting point.

Q8. Answer: (c)

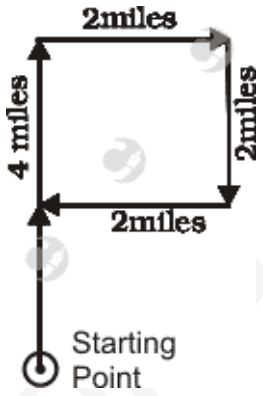

He is now in north direction.

Q9. Answer: (b)

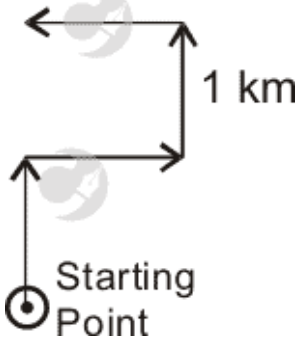

Now, she is moving towards West.

Q10. Answer: (d)

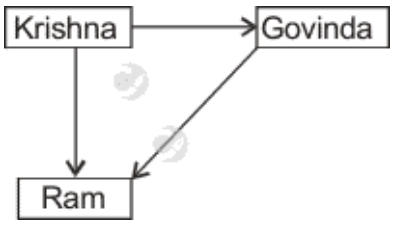

Ram's house is to the South-West of Govinda's house.

Q11. Answer: (a)

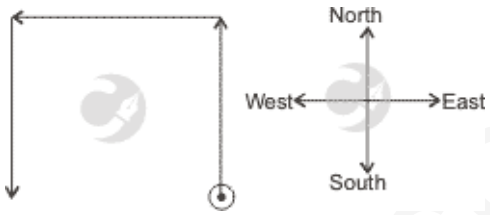

Now, he is facing South.

Q12. Answer: (c)

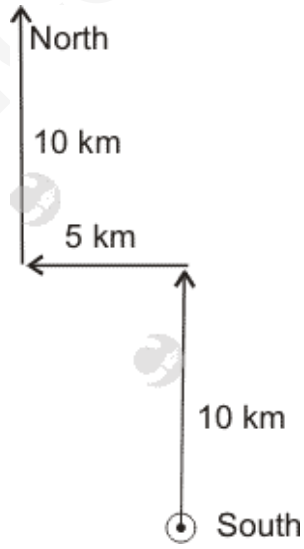

Now, he is in north direction.

careericons.com

Q13. Answer: (d)

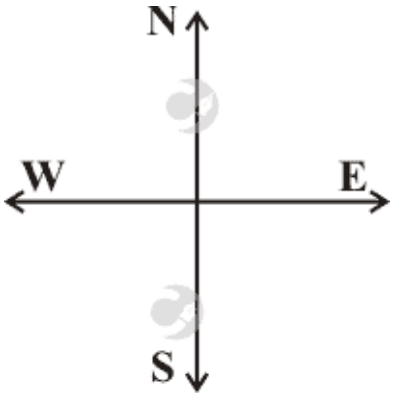

Sunrises in the east in the morning.

So, in the morning, the shadow falls towards the west Now.

Copal's shadow falls to the right. So. W « he is standing, facing South.

Q14. Answer: (b)

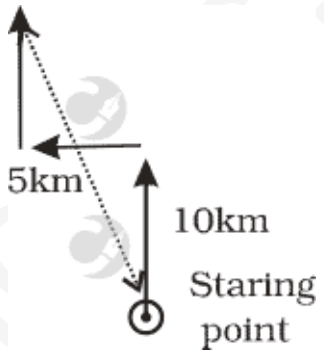

It is clear from the diagram that the taxi driver is in the North-West direction with reference to the starting point.

But there is no such option. Therefore, North will be the answer.

Q15. Answer: (d)

The movements of Radhika from A to B. B to C. C to D and D to A.

Clearly, she is finally moving in the direction DA i.e. North-west.

On our site **Careerions.com**, You can find all the content you need to prepare for any kind of exam like. **Verbal Reasoning, Non-Verbal Reasoning, Aptitude, English, Computer, History, Polity, Economy, Geography, General Science, General Awareness** & So on. Make use of our expert-curated content to get an edge over your competition and prepare for your exams effectively.

Practice with our **Free Practice MCQs, Mock Tests Series, Online Quiz** and get an idea of the real exam environment. Keep track of your progress with our detailed performance reports. They are perfect for competitive exam preparation, as well as for brushing up on basic & fundamental knowledge. The questions are updated regularly to keep up with the changing syllabuses.

careericons.com