MIRROR IMAGES BASED NON VERBAL REASONING PRACTICE QUESTIONS AND ANSWERS PDF WITH EXPLANATION

For All Competitive SSC, Bank, IBPS, UPSC, Railway, IT & Other Govt. Exams

Created By Careericons Team

Directions for the following questions :

In each of the following questions, you are asked to find the mirror image of the clock. Here you are provided with four options which shows time. Choose the exact time which will be the mirror image of the clock showing time.

Q1. When seen through a mirror, a clock shows 11 : 20. The correct time is

a) 11 : 40

b) 12 : 40

c) 12 : 20

d) 2 : 20

e) None of the above

Q2. By looking in a mirror, it appears that it is 9 : 30 in the clock. What is the real time?

a) 3 : 30

b) 4 : 30

c) 2 : 30

d) 5 : 30

e) None of these

Q3. Looking into the mirror, the clock shows 1: 40 as the time. The actual time is

a) 11 : 40

b) 9 : 20

careericons.com

c) 10 : 20

d) 12 : 20

e) 11 : 20

Q4. What will be the mirror image of a wall-clock, which shows 11 : 45

a) 1 : 15

b) 1 : 10

c) 12 : 20

d) 2 : 15

e) none of the above

5000+ FREE NON VERBAL REASONING QUESTION BANK FOR ALL SSC, UPSC, BANK, RAILWAY EXAMS

Free Practice MCQs » Download More PDF » Free Online Quiz »

Q5. Find the mirror image of a clock showing time as 6 : 30

a) 4 : 30

b) 5 : 30

c) 12 : 30

d) 10 : 30

e) None of these

Q6. Find the exact mirror imageof the clock showing 06 : 00 as time?

a) 06 : 00

b) 12 : 00

c) 12 : 30

d) 06 : 30

---

careericons.com

Q7. What will be the mirror image of a wall-clock, which shows 07 : 15?

a) 09 : 25

b) 03 : 35

c) 04 : 45

d) 09 : 15

Q8. As 03 : 40 is the corrcet time showing in the clock, then what will be the mirror image of it?

a) 04 : 40

b) 08 : 20

c) 09 : 20

d) 07 : 20

Q9. The mirror image of a clock shows 07 : 50 as time, What will be the time showing in real clock?

a) 04 : 10

b) 02 : 20

c) 03 : 10

d) 10 : 40

Q10. Find the real-time of a clock, which its mirror image showing 06 : 55 ?

a) 11 : 35

b) 02 : 25

c) 12 : 25

d) 05 : 05

Read More mirror images Question and Answes »

Answers to the above questions :

careericons.com

Q1.

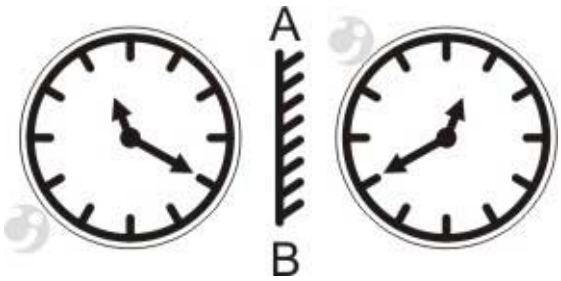

Answer: (b)

Q2.

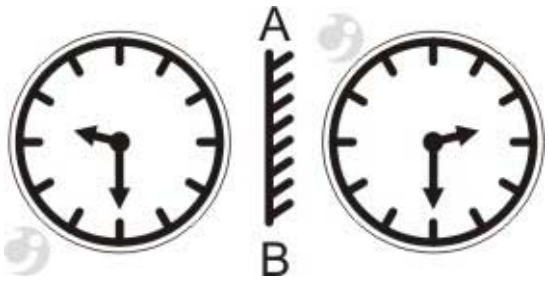

Answer: (c)

Q3.

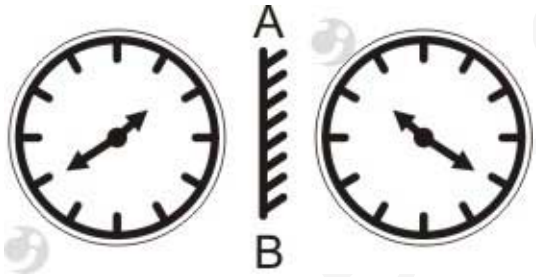

Answer: (c)

5000+ NON VERBAL REASONING TOPIC WISE MCQ QUESTION BANK WITH SOLVED ANSWERS & FREE PDF

ANALOGY MIRROR IMAGES WATER IMAGES BOATS & STREAMS

COMPLETION OF INCOMPLETE PATTERN FIGURE FORMATION & ANALYSIS

PAPER FOLDING PATTERN OR SQUARE COMPLETION CUBES & DICE

GROUPING OF FIGURES RULE DETECTION

Q4.

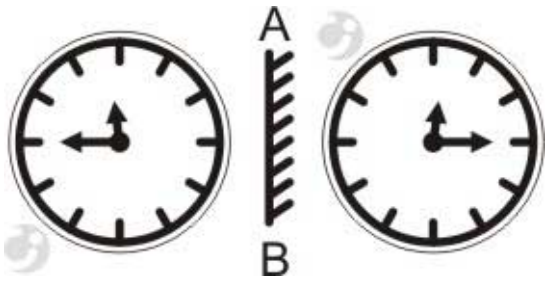

Answer: (e)

Q5.

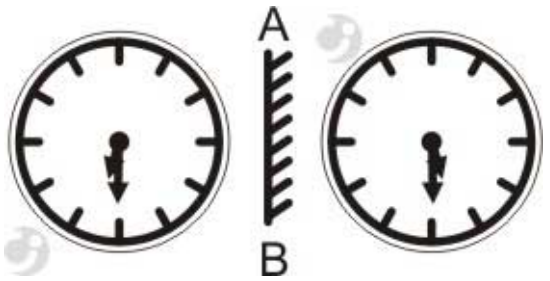

Answer: (b)

Q6.

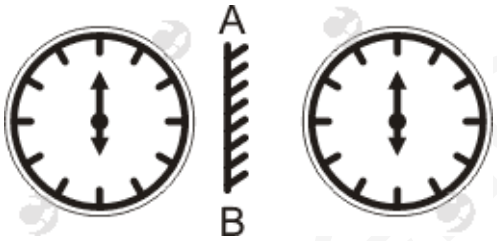

Answer: (a)

Q7.

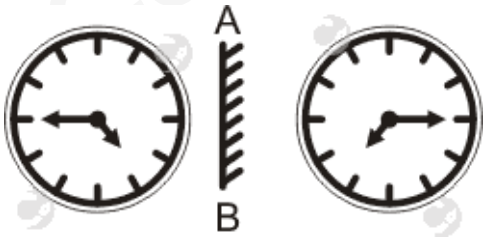

Answer: (c)

Q8.

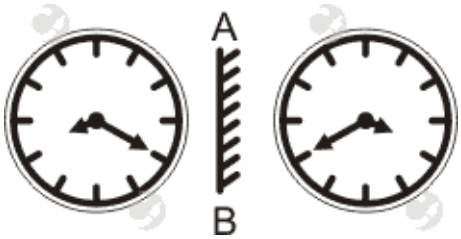

Answer: (b)

Q9.

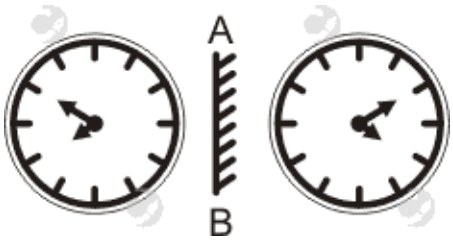

Answer: (a)

Q10.

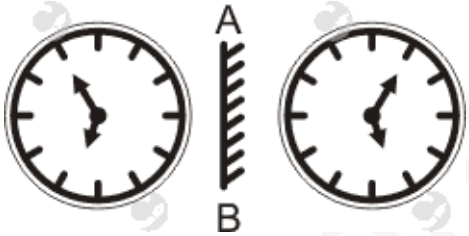

Answer: (d)

On our site **Careerions.com**, You can find all the content you need to prepare for any kind of exam like. **Verbal Reasoning, Non-Verbal Reasoning, Aptitude, English, Computer, History, Polity, Economy, Geography, General Science, General Awareness** & So on. Make use of our expert-curated content to get an edge over your competition and prepare for your exams effectively.

Practice with our **Free Practice MCQs, Mock Tests Series, Online Quiz** and get an idea of the real exam environment. Keep track of your progress with our detailed performance reports. They are perfect for competitive exam preparation, as well as for brushing up on basic & fundamental knowledge. The questions are updated regularly to keep up with the changing syllabuses.