ANALOGY BASED NON VERBAL REASONING PRACTICE QUESTIONS AND ANSWERS PDF WITH EXPLANATION

For All Competitive SSC, Bank, IBPS, UPSC, Railway, IT & Other Govt. Exams

Created By Careericons Team

Directions for the following questions :

In each of the following questions, two pairs of problem figures marked 1, 2, and 3, 4 are given, followed by four answer figures. Select the best answer figure to substitute element 4 in the problem figure. So, that element 3 is related to element 4 in the same way as element 1 is related to the element 2.

NOTE: To establish the relationship, consider the maximum aspects of the figure (i.e., size, shape, direction, movement, etc). The number of that answer figure which can be a alternative for problem figure.

Q1.

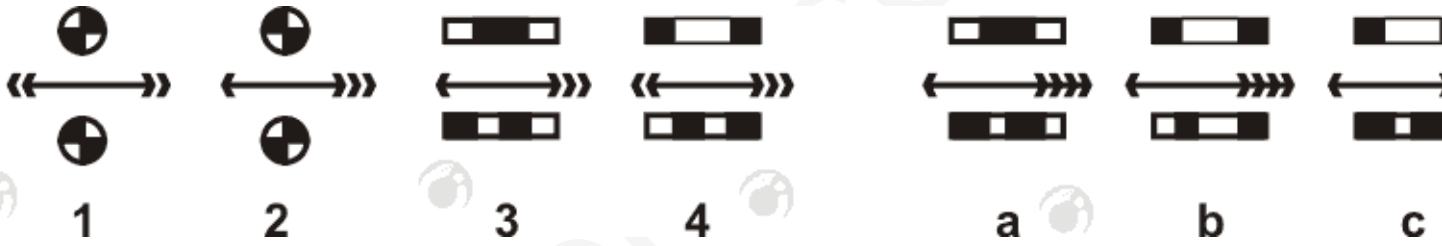

a) d

b) c

c) a

d) b

Q2.

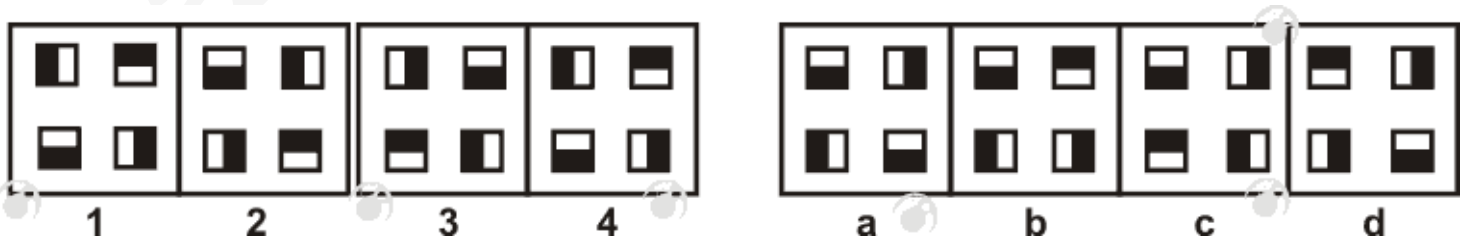

a) d

b) c

c) b

d) a

Q3.

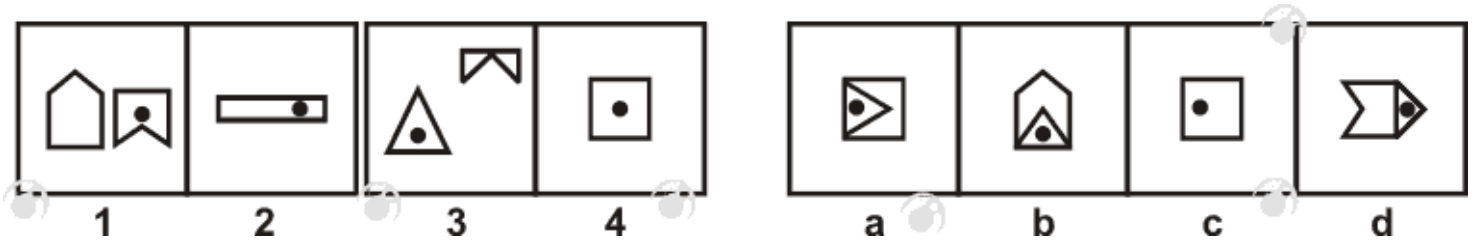

a) a

b) b

c) c

d) d

Q4.

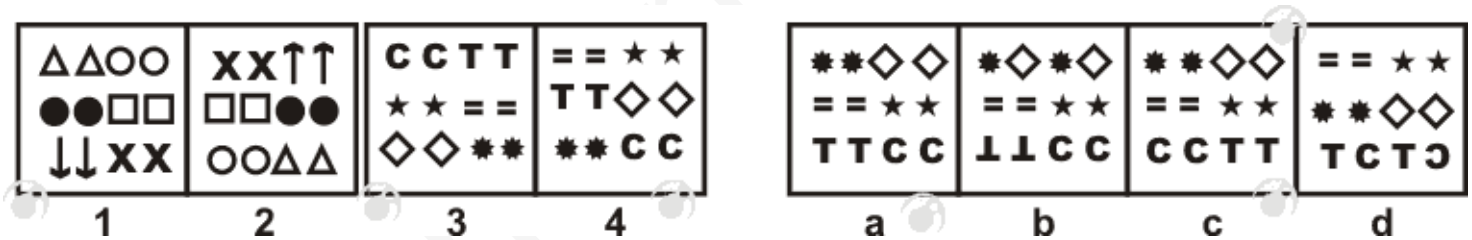

a) a

b) b

c) c

d) d

5000+ FREE NON VERBAL REASONING QUESTION BANK FOR ALL SSC, UPSC, BANK, RAILWAY EXAMS

Free Practice MCQs » Download More PDF » Free Online Quiz »

Q5.

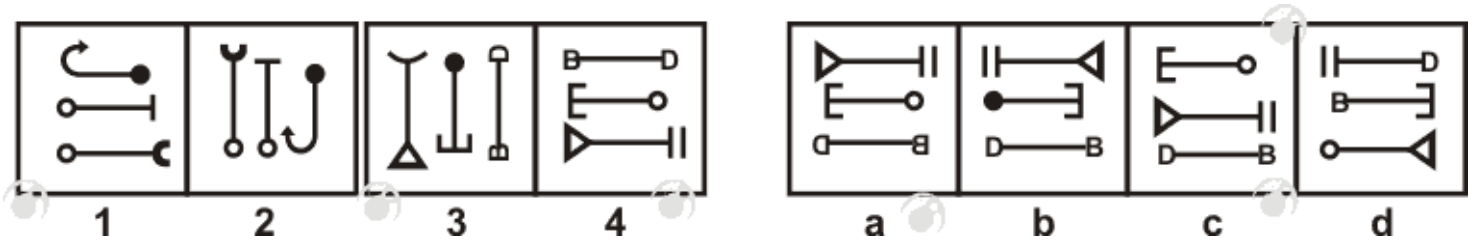

a) a

b) b

c) c

d) d

Q6.

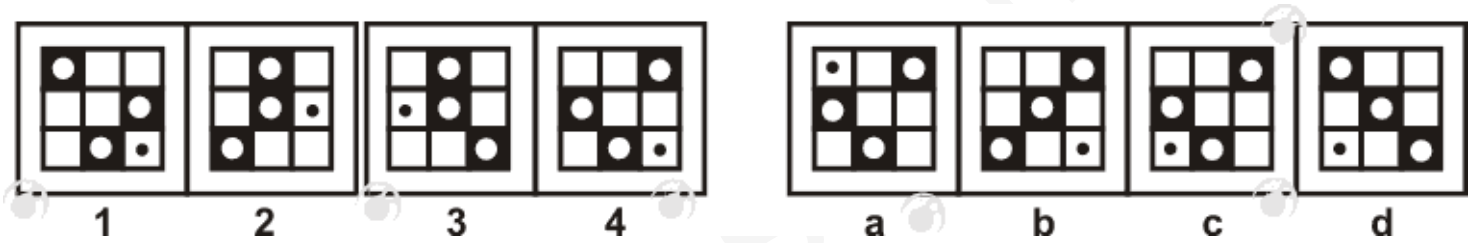

a) d

b) c

c) b

d) a

Q7.

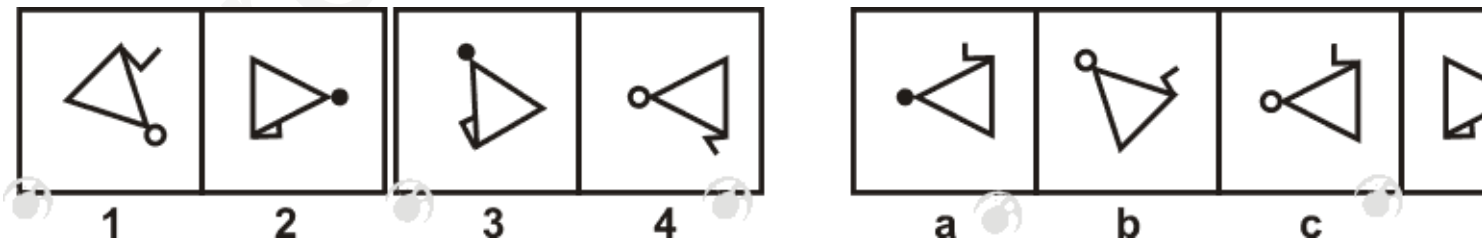

a) d

b) c

c) a

d) b

Q8.

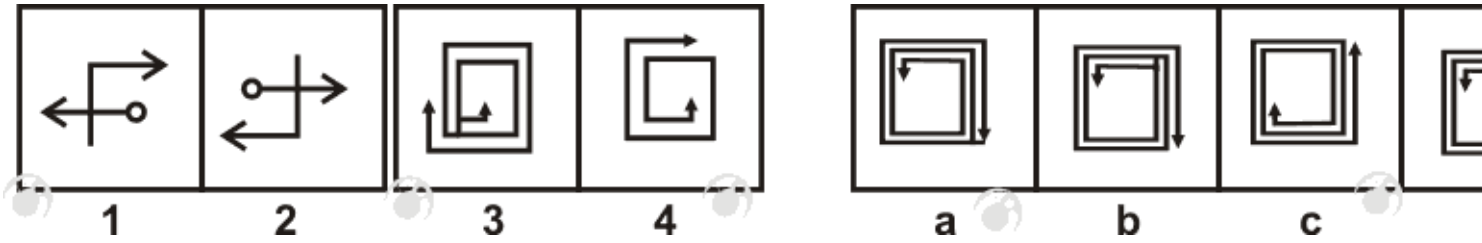

a) a

b) b

c) c

d) d

Read More analogy Question and Answes »

Answers to the above questions :

Q1.

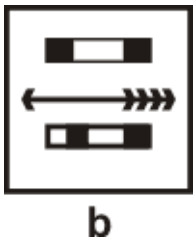

Answer: (d)

Q2.

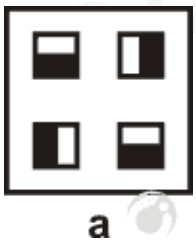

Answer: (d)

careericons.com

Q3.

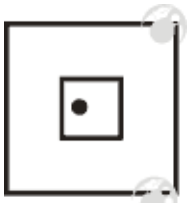

Answer: (c)

c

5000+ NON VERBAL REASONING TOPIC WISE MCQ QUESTION BANK WITH SOLVED ANSWERS & FREE PDF

ANALOGY MIRROR IMAGES WATER IMAGES BOATS & STREAMS

COMPLETION OF INCOMPLETE PATTERN FIGURE FORMATION & ANALYSIS

PAPER FOLDING PATTERN OR SQUARE COMPLETION CUBES & DICE

GROUPING OF FIGURES RULE DETECTION

Q4.

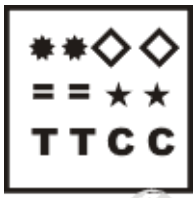

Answer: (a)

a

Q5.

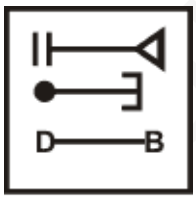

Answer: (b)

b

Q6.

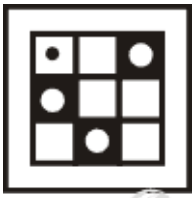

Answer: (d)

a

Q7.

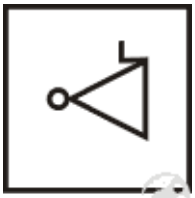

Answer: (b)

c

Q8.

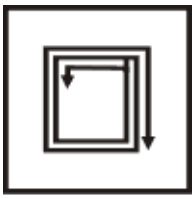

Answer: (b)

b

On our site **Careerions.com**, You can find all the content you need to prepare for any kind of exam like. **Verbal Reasoning, Non-Verbal Reasoning, Aptitude, English, Computer, History, Polity, Economy, Geography, General Science, General Awareness** & So on. Make use of our expert-curated content to get an edge over your competition and prepare for your exams effectively.

Practice with our **Free Practice MCQs, Mock Tests Series, Online Quiz** and get an idea of the real exam environment. Keep track of your progress with our detailed performance reports. They are perfect for competitive exam preparation, as well as for brushing up on basic & fundamental knowledge. The questions are updated regularly to keep up with the changing syllabuses.

careericons.com