ANALOGY BASED NON VERBAL REASONING PRACTICE QUESTIONS AND ANSWERS PDF WITH EXPLANATION

For All Competitive SSC, Bank, IBPS, UPSC, Railway, IT & Other Govt. Exams

Created By Careericons Team

Directions for the following questions :

In each of the following questions, a related pair of figures (unnumbered) is followed by five other pairs of figures numbered as 1, 2, 3, 4, and 5. Out of tht five pairs, select the pair that has a relationship similar to that in the un-numbered pair. The best answer is to be selected from a group of slightly close choices.

Q1.

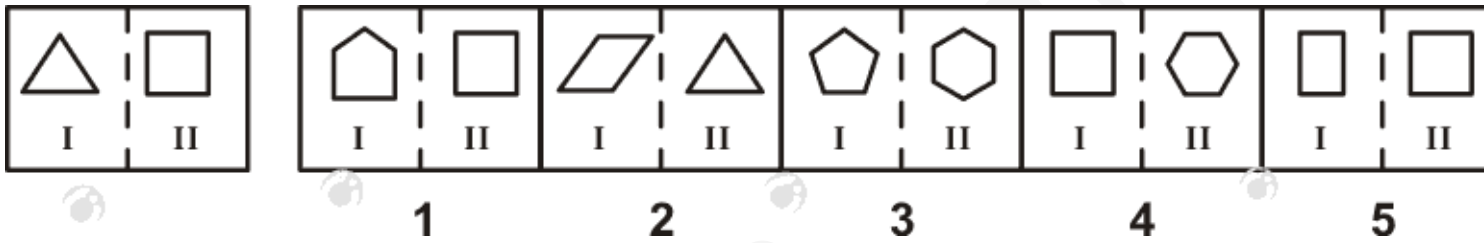

a) 1

b) 2

c) 3

d) 4

e) 5

Q2.

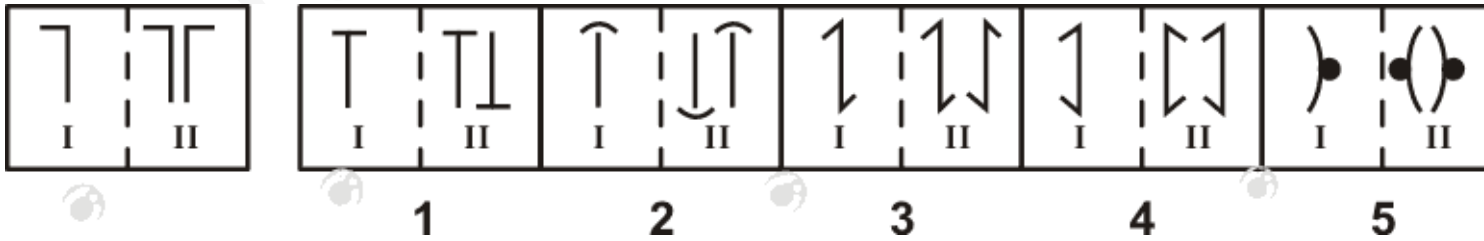

a) 1

b) 2

c) 3

d) 4

e) 5

Q3.

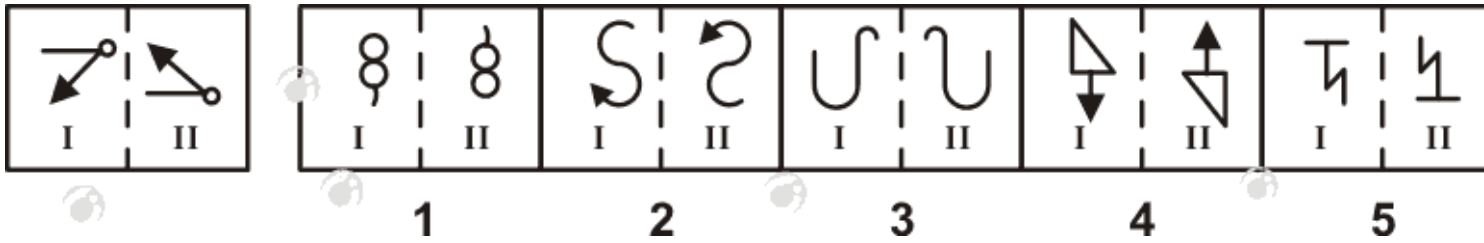

a) 3

b) 1

c) 2

d) 5

e) 4

Q4.

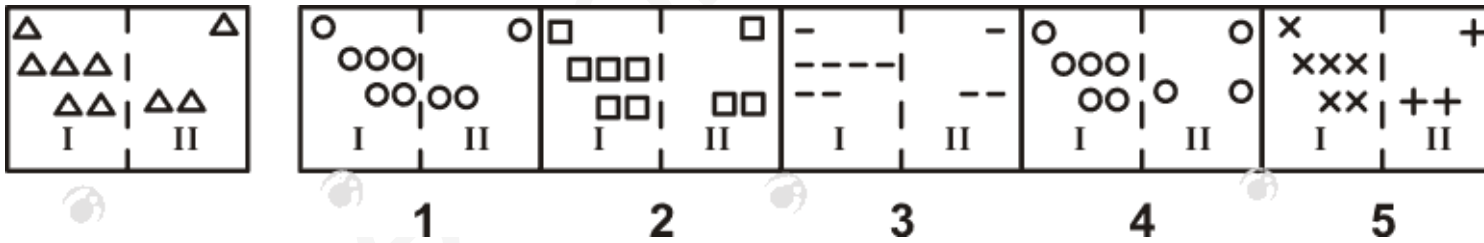

a) 4

b) 1

c) 5

d) 2

e) 3

5000+ FREE NON VERBAL REASONING QUESTION BANK FOR ALL SSC, UPSC, BANK, RAILWAY EXAMS

Free Practice MCQs » Download More PDF » Free Online Quiz »

Q5.

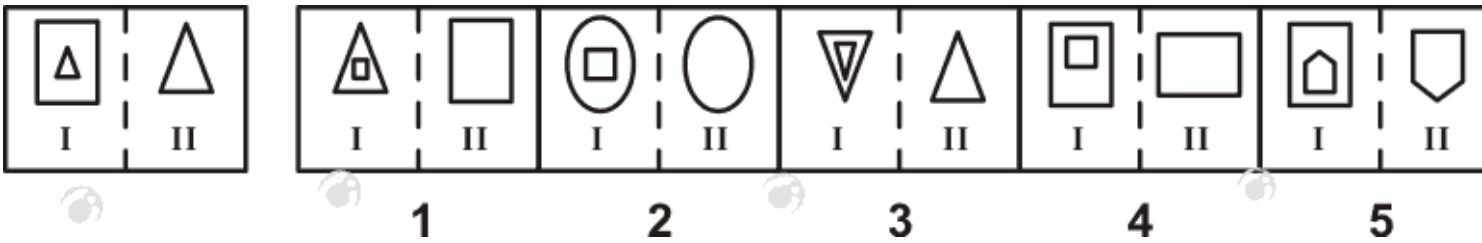

a) 5

b) 4

c) 3

d) 2

e) 1

Q6.

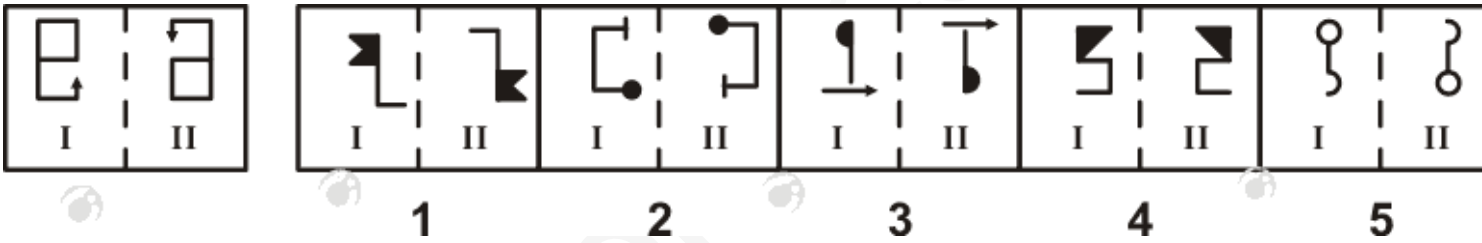

a) 1

b) 2

c) 3

d) 4

e) 5

Q7.

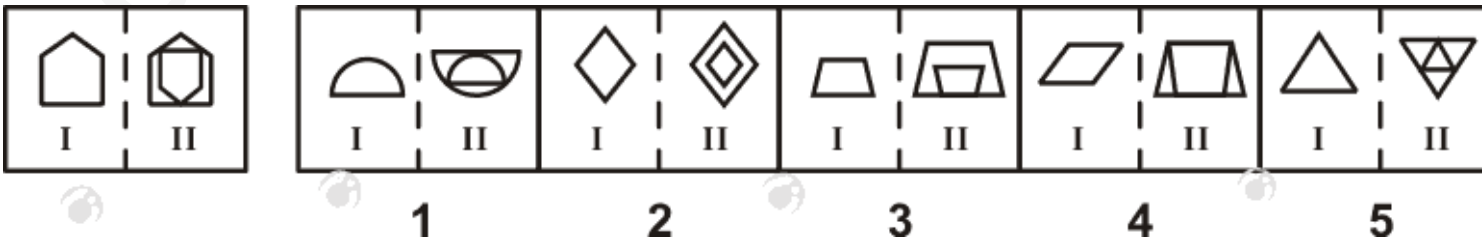

a) 3

b) 2

c) 5

d) 4

e) 1

Q8.

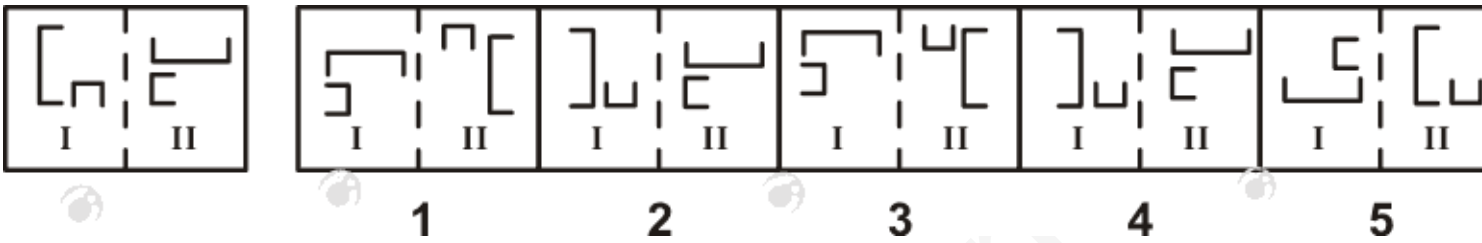

a) 5

b) 3

c) 1

d) 2

e) 4

Q9.

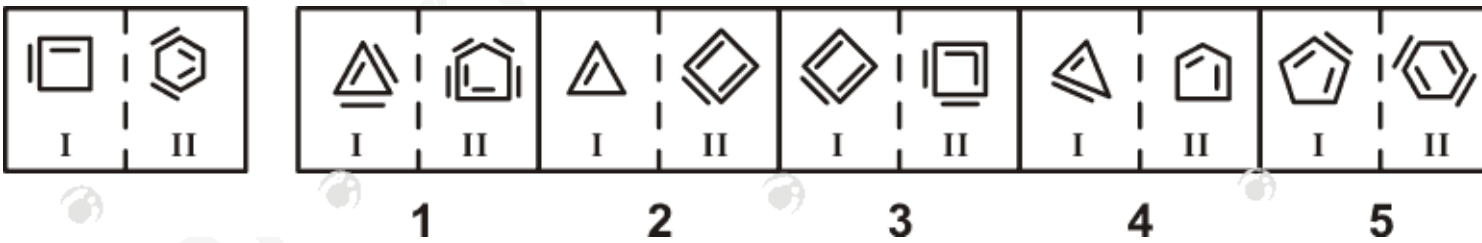

a) 5

b) 4

c) 3

d) 2

e) 1

Q10.

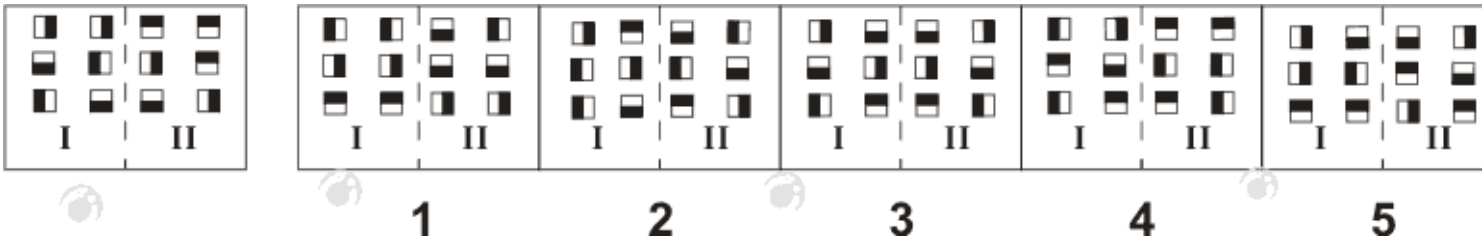

a) 1

b) 2

c) 3

d) 4

e) 5

Q11.

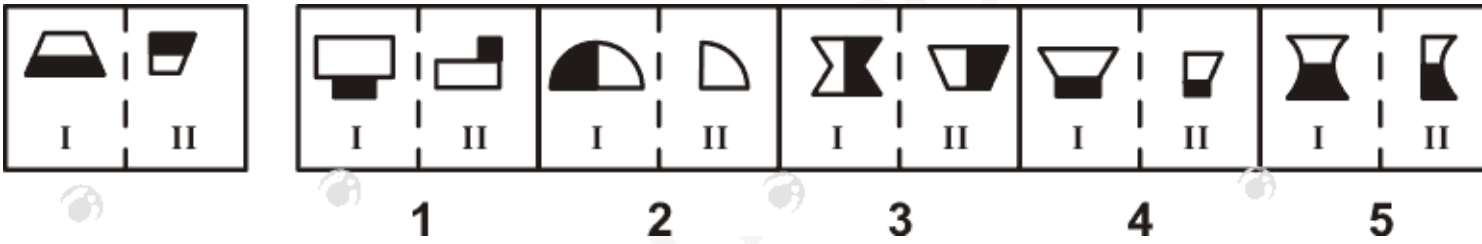

a) 3

b) 4

c) 5

d) 2

e) 1

Q12.

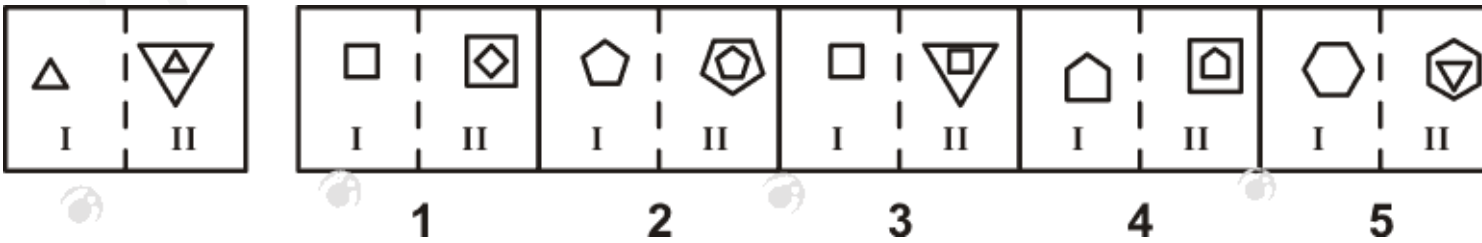

a) 4

b) 1

c) 3

d) 2

e) 5

1000+ FREE ANALOGY BASED QUESTIONS AND ANSWERS FOR ALL COMPETITIVE EXAMS

Free Practice MCQs » Download More PDF » Free Online Quiz »

Read More analogy Question and Answes »

Answers to the above questions :

Q1.

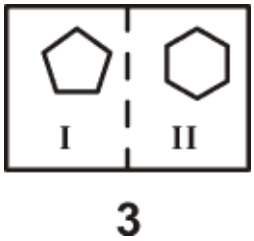

Answer: (c)

Q2.

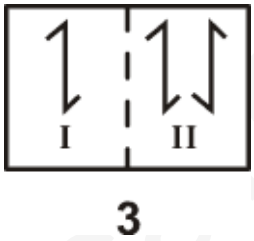

Answer: (c)

Q3.

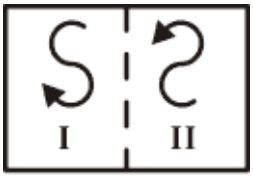

Answer: (c)

careericons.com

2

5000+ NON VERBAL REASONING TOPIC WISE MCQ QUESTION BANK WITH SOLVED ANSWERS & FREE PDF

ANALOGY MIRROR IMAGES WATER IMAGES BOATS & STREAMS

COMPLETION OF INCOMPLETE PATTERN FIGURE FORMATION & ANALYSIS

PAPER FOLDING PATTERN OR SQUARE COMPLETION CUBES & DICE

GROUPING OF FIGURES RULE DETECTION

Q4.

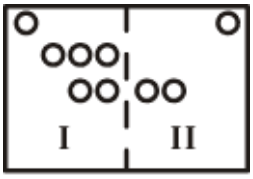

Answer: (b)

1

Q5.

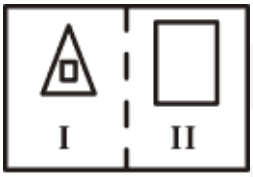

Answer: (e)

1

Q6.

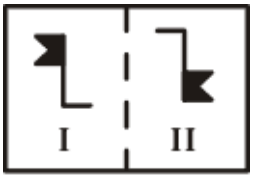

Answer: (a)

careericons.com

1

Q7.

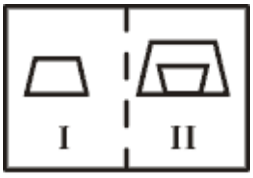

Answer: (a)

3

Q8.

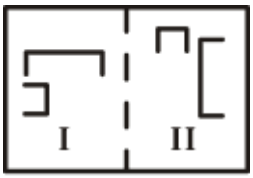

Answer: (c)

1

Q9.

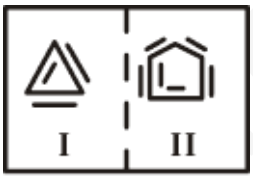

Answer: (e)

2

Q10.

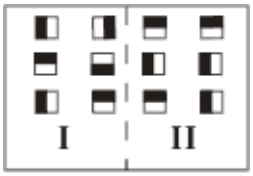

Answer: (d)

eericons.com

2

Q11.

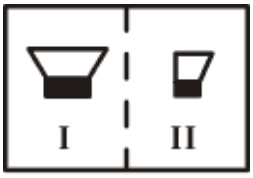

Answer: (b)

4

Q12.

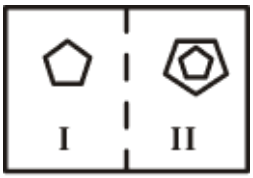

Answer: (d)

2

On our site **Careerions.com**, You can find all the content you need to prepare for any kind of exam like. **Verbal Reasoning, Non-Verbal Reasoning, Aptitude, English, Computer, History, Polity, Economy, Geography, General Science, General Awareness** & So on. Make use of our expert-curated content to get an edge over your competition and prepare for your exams effectively.

Practice with our **Free Practice MCQs, Mock Tests Series, Online Quiz** and get an idea of the real exam environment. Keep track of your progress with our detailed performance reports. They are perfect for competitive exam preparation, as well as for brushing up on basic & fundamental knowledge. The questions are updated regularly to keep up with the changing syllabuses.

careericons.com